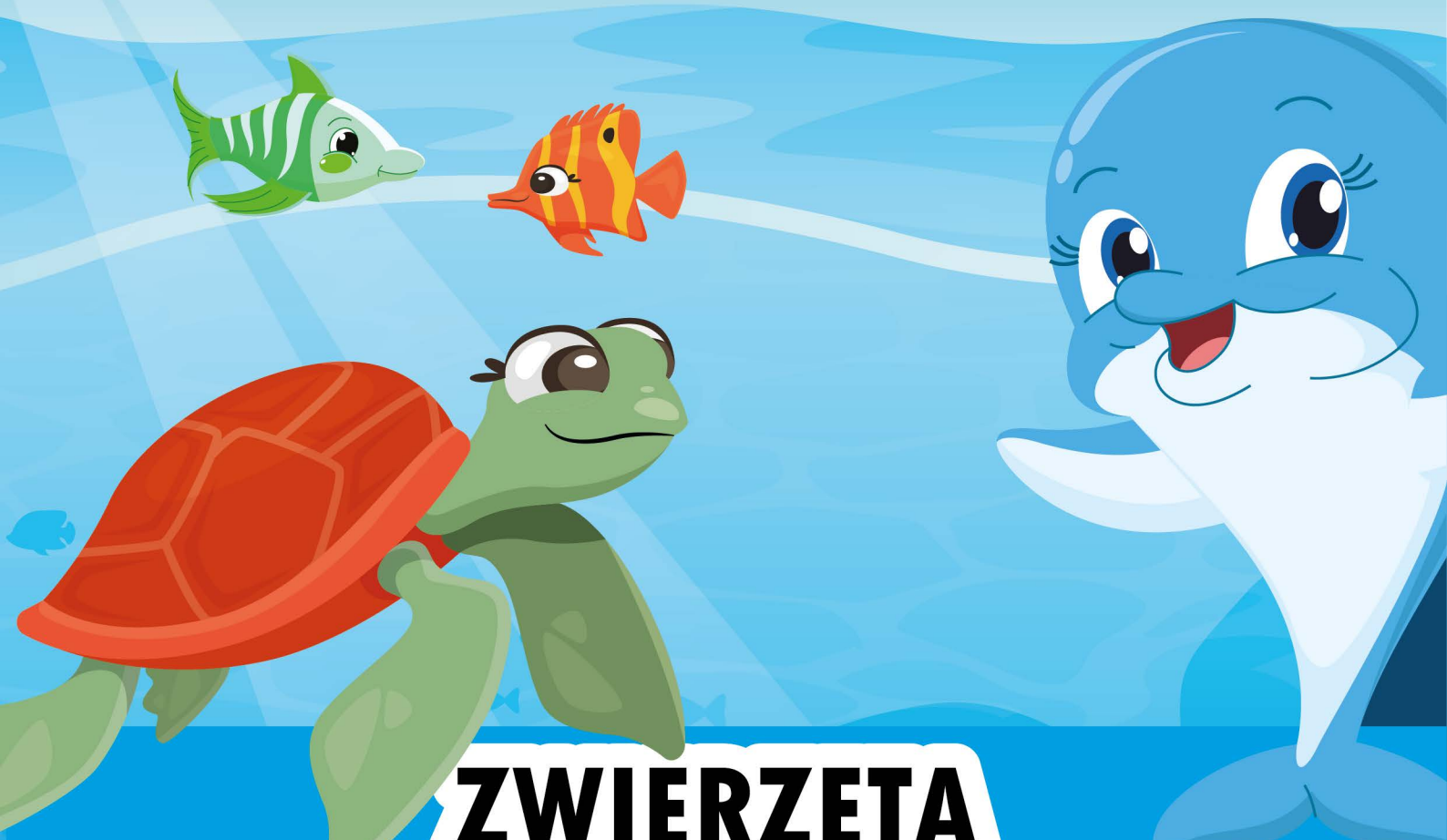

ZWIERZĘTA Z GŁĘBIN MÓRZ I OCEANÓW

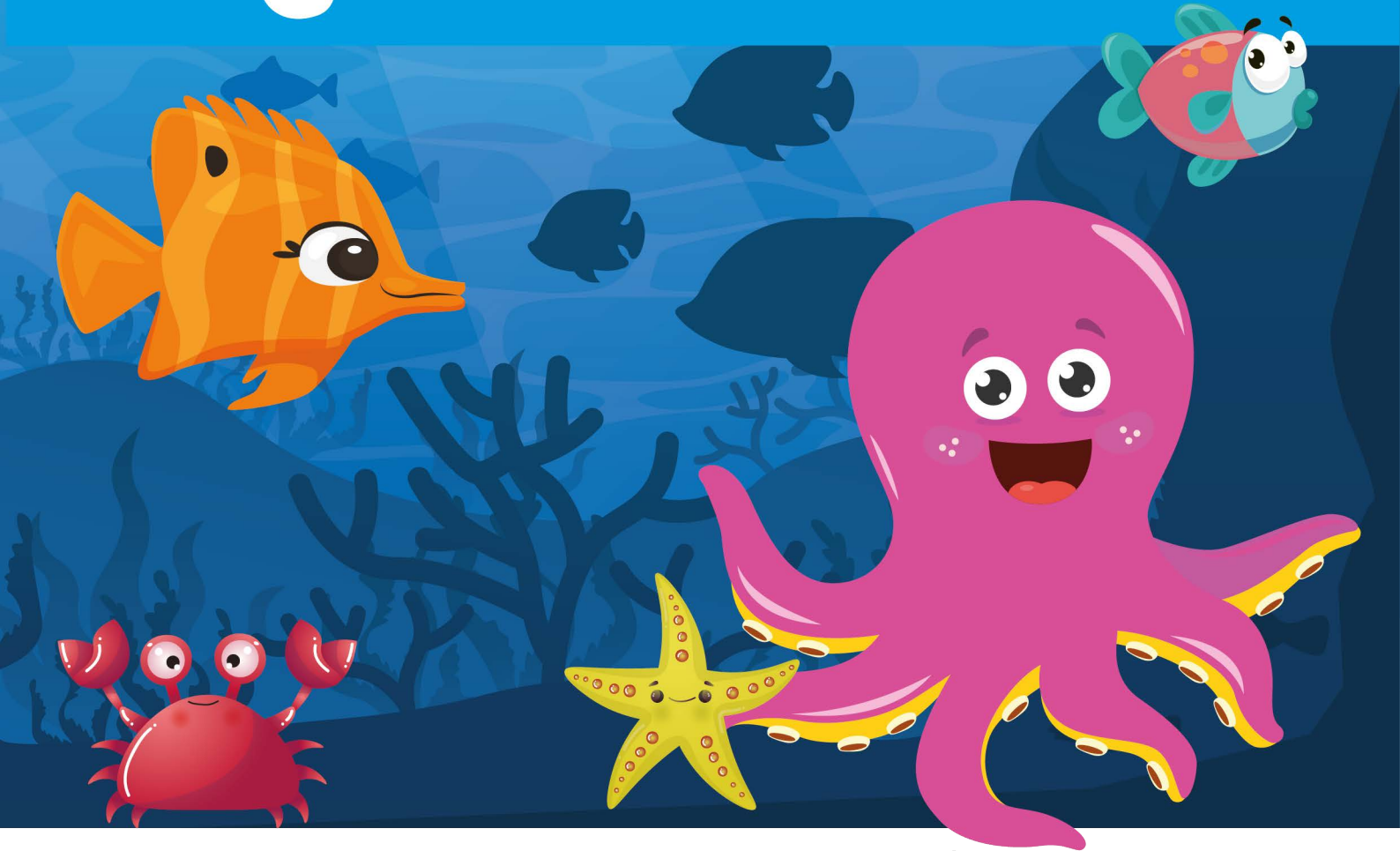

ZWIERZĘTA Z GŁĘBIN MÓRZ I OCEANÓW

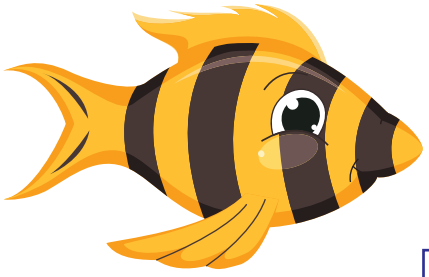

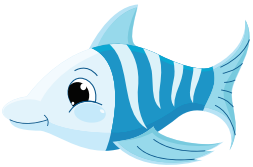

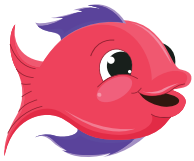

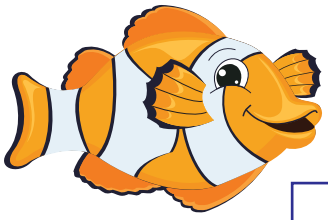

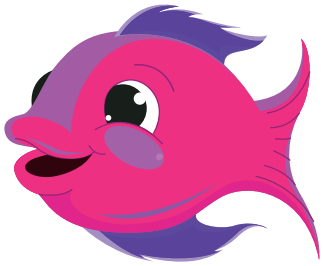

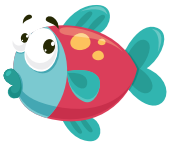

ZAZNACZ, KTÓRE ZWIERZE JEST WIĘKSZE?

ZWIERZĘTA Z GŁĘBIN MÓRZ I OCEANÓW

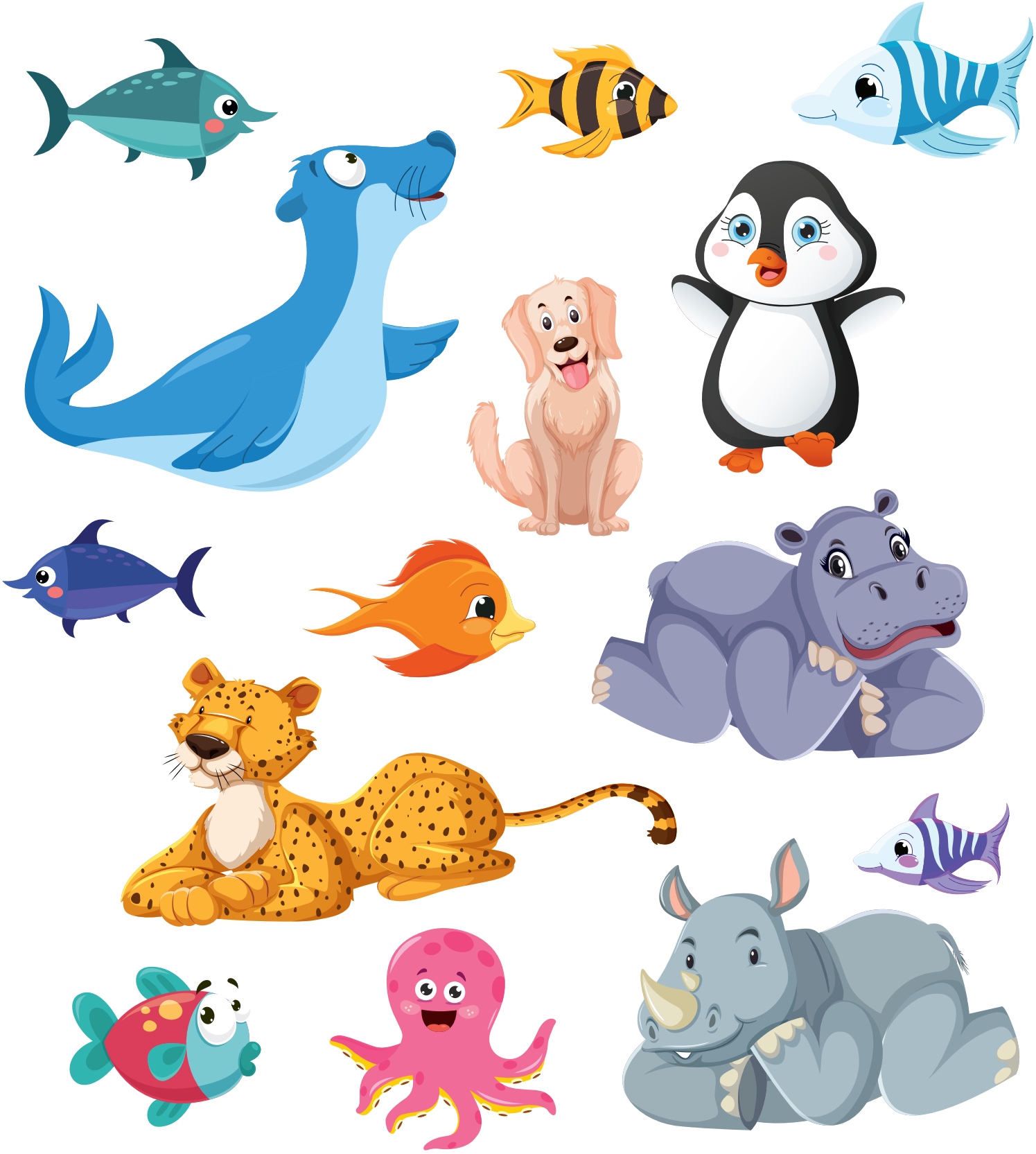

ZAZNACZ ZWIERZĘTA, KTÓRY ŻYJĄ W MORZU, ILE ICH JEST?

ZWIERZĘTA Z GŁĘBIN MÓRZ I OCEANÓW

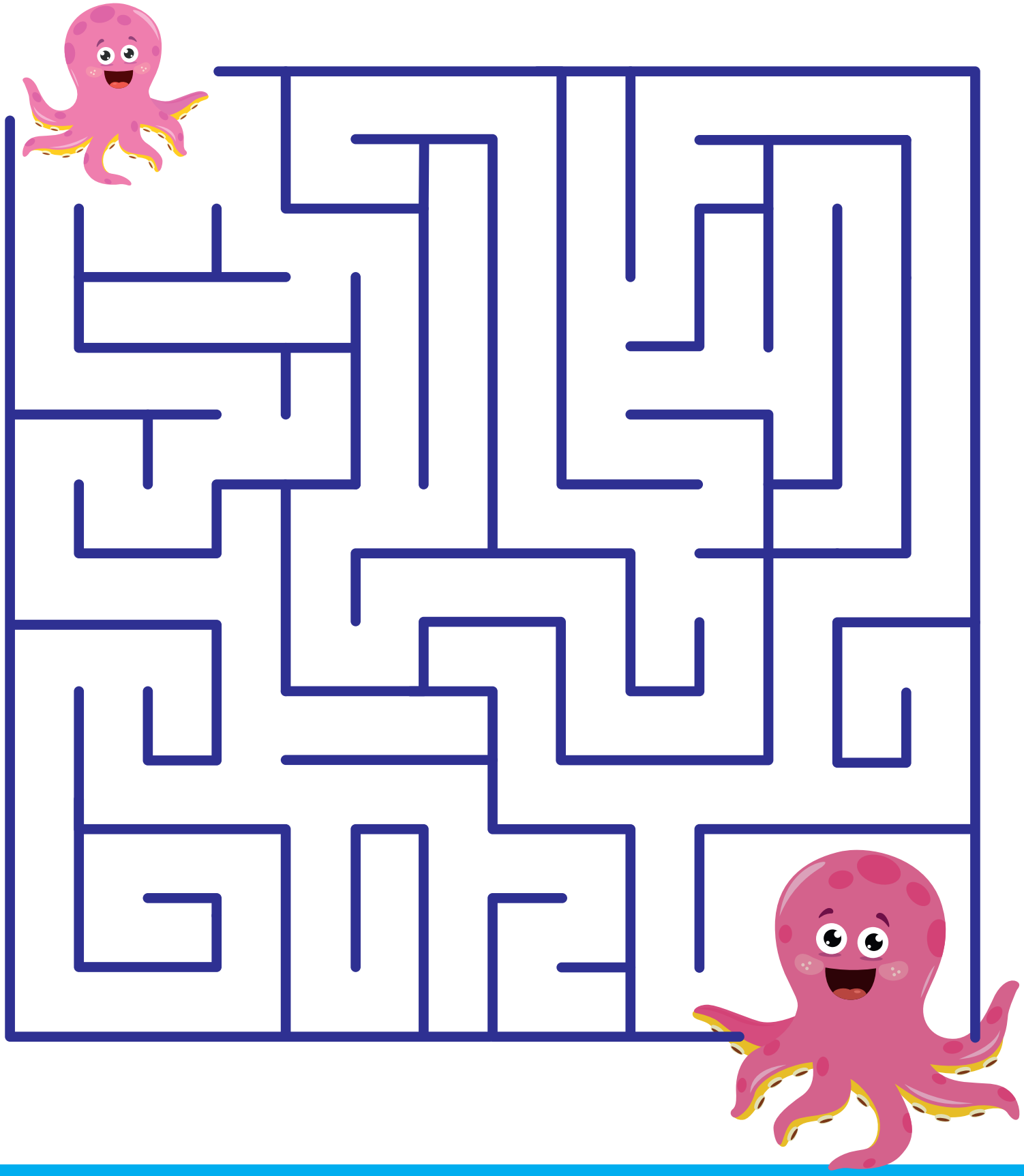

DOPROWADŹ MAŁĄ OŚMIORNICZKĘ DO MAMY

ZWIERZĘTA Z GŁĘBIN MÓRZ I OCEANÓW

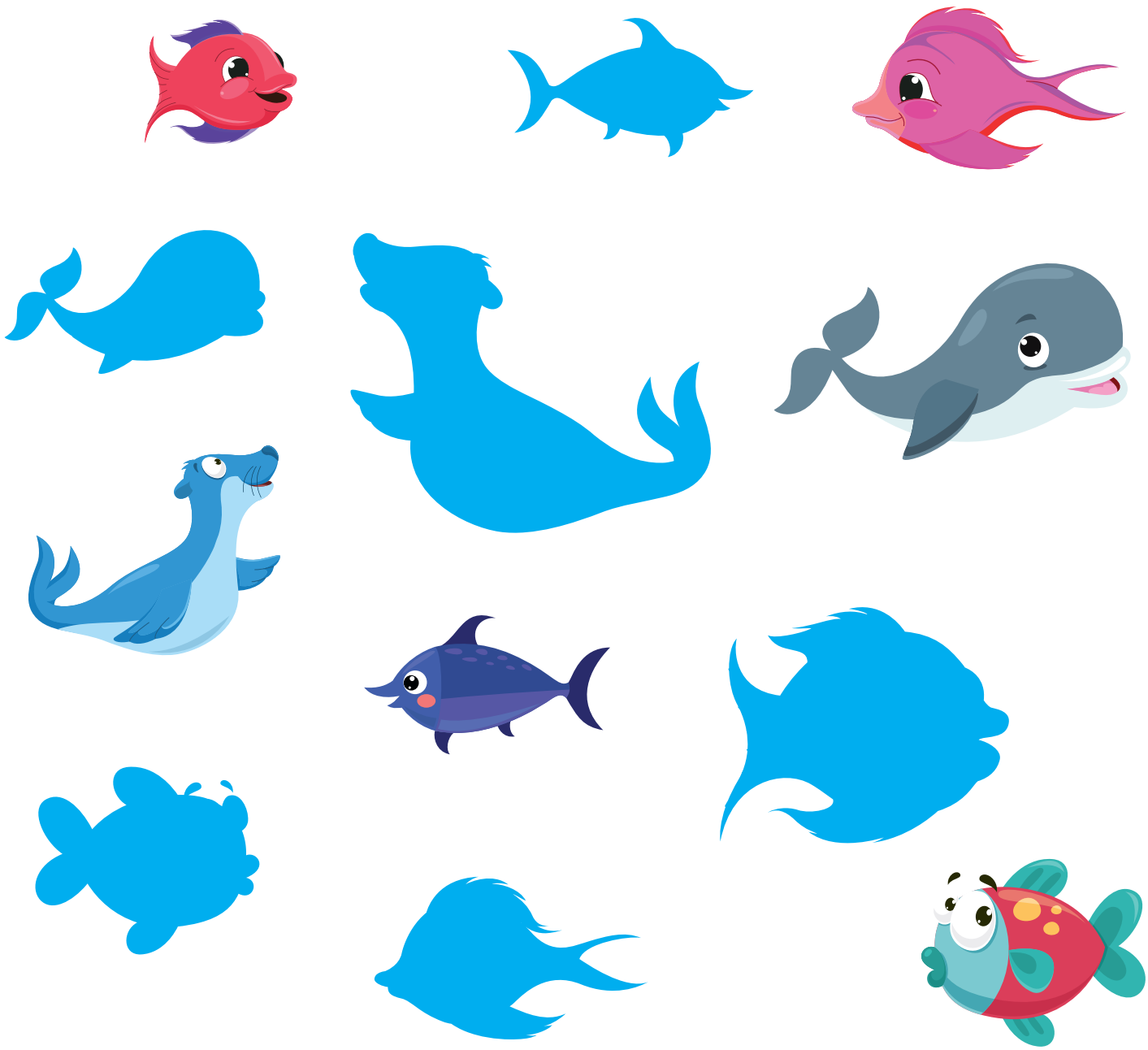

POŁĄCZ W PARY CIEŃ ZE ZWIERZAKIEM

ILE JEST PAR ZWIERZAKÓW?

PAMIĘTAJ PARA TO DWA ELEMENTY
NP. MY MAMY JEDNĄ PARĘ NÓG I JEDNĄ PARĘ RĄK

ZWIERZĘTA Z GŁĘBIN MÓRZ I OCEANÓW

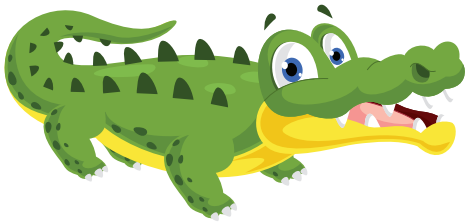

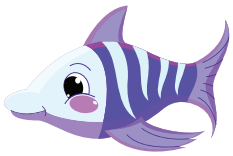

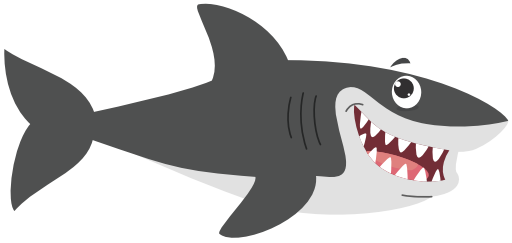

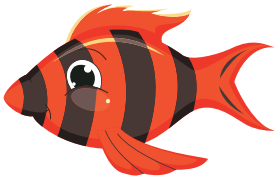

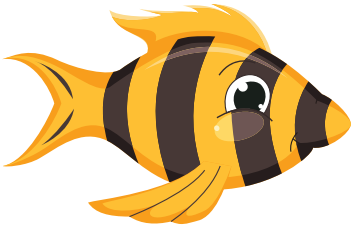

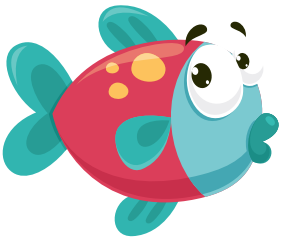

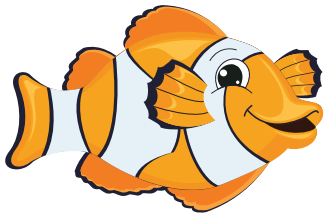

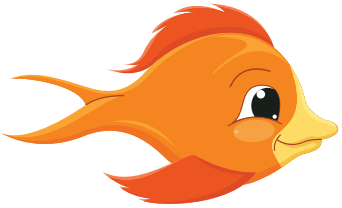

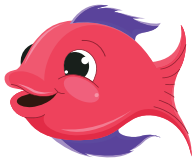

ZAZNACZ ZWIERZAKI, KTÓRE SĄ ZWRÓCONE W PRAWO.
ILE ICH JEST?

ZWIERZĘTA Z GŁĘBIN MÓRZ I OCEANÓW

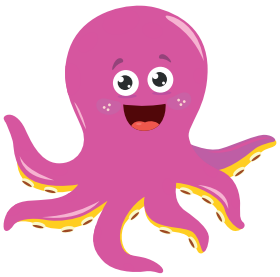

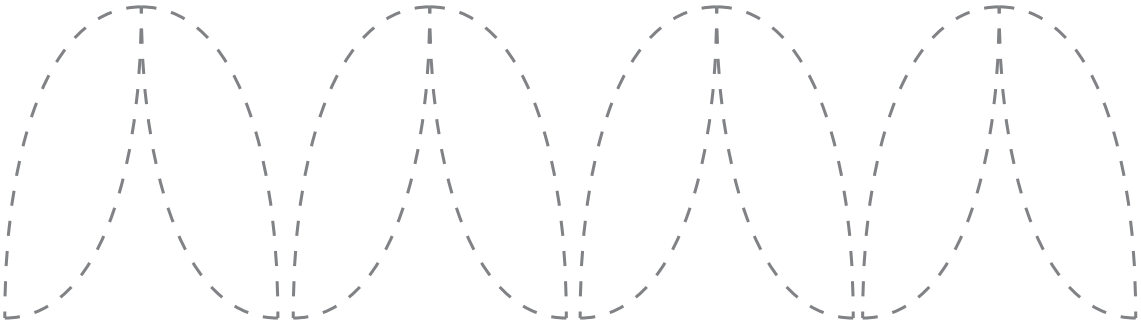

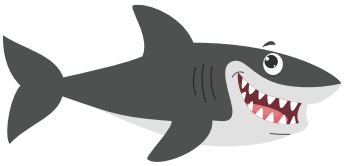

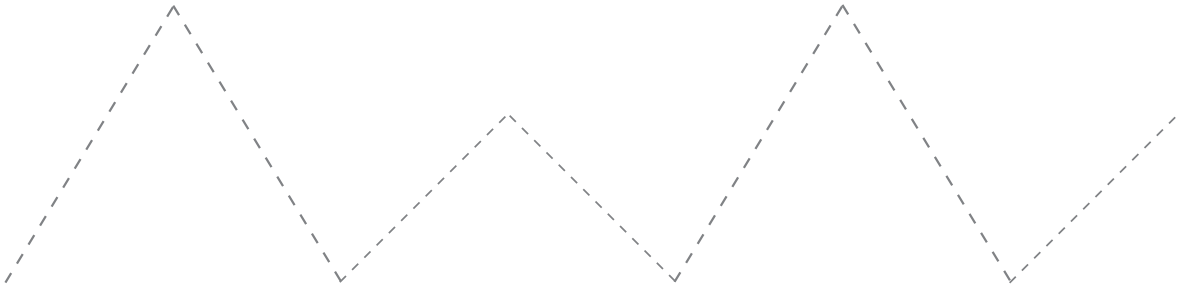

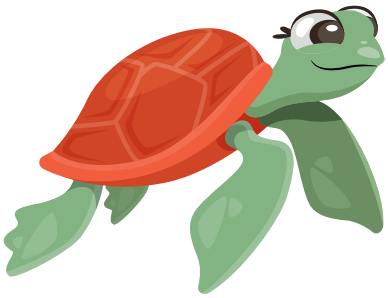

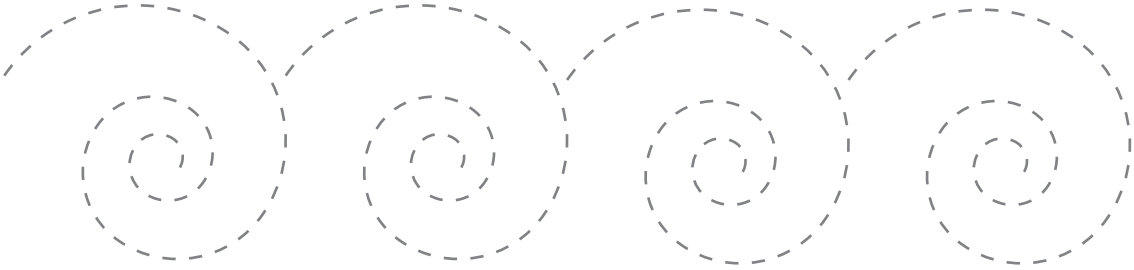

RYSUJ PO ŚLADZIE